MATEMÁTICA II

Nome : ..... Turma : .....

Data : ..... Obs. : .....

Centenas, Dezenas e Unidades

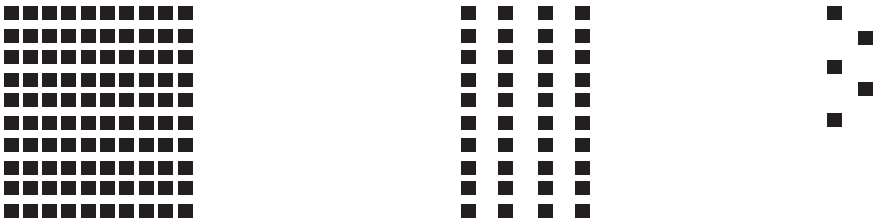

Bloco de 100 (u) | Barra de 10 (u) | Cubos de 1 (u)

Centenas	Dezenas	Unidades
1	4	5

Decomposição

100 + 40 + 5

Numeração árabe

145

Escrita por extenso

Cento e quarenta e cinco

: Observa o exemplo acima e completa.

1.)

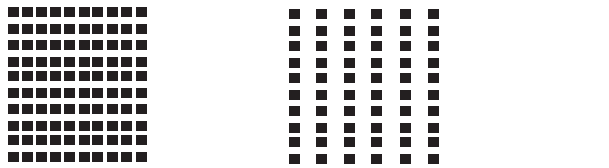

Centenas | Dezenas | Unidades

C | D | U

2.)

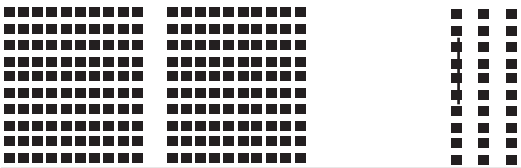

Centenas | Dezenas | Unidades

C | D | U

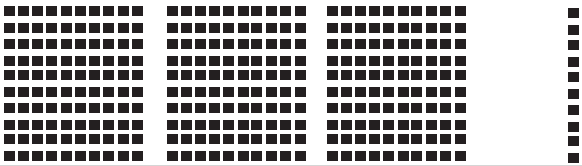

3

Centenas | Dezenas | Unidades

C | D | U